Name: _____ Date: _____

1.

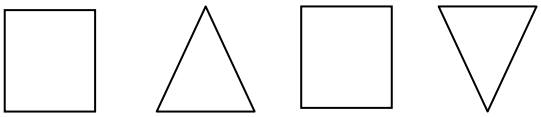

Finish the pattern.

_____ _____ _____

2. Show me 2 ways to make 5.

3. 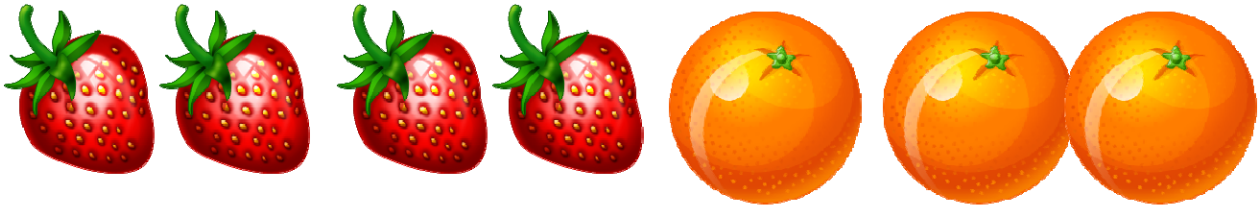

4 + 3 = _____

4. 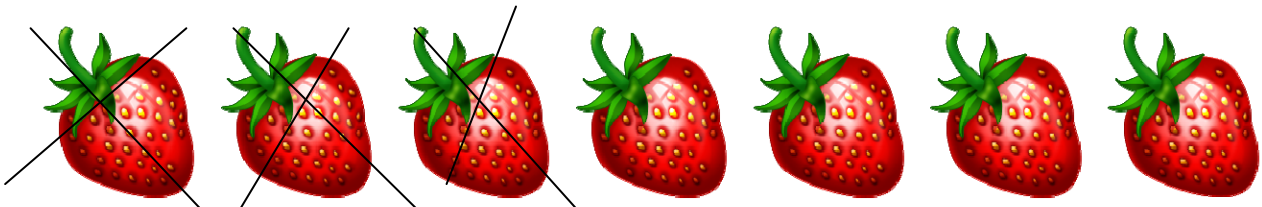

7 −3 = _____

5. Fill in the missing numbers.

5, _____, 15, 20, _____, _____, 35, 40, _____